D2 HW

Name: _____

Measuring Centimeters

Measure each object with the ruler shown. Round to the nearest centimeter.

a.

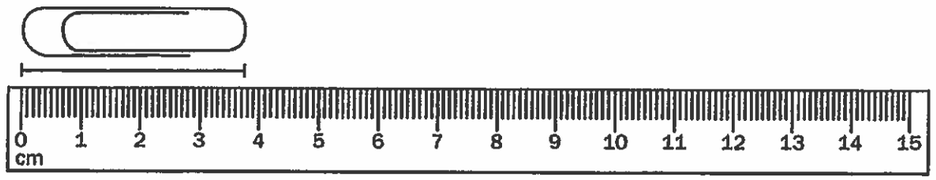

about 4 cm

b.

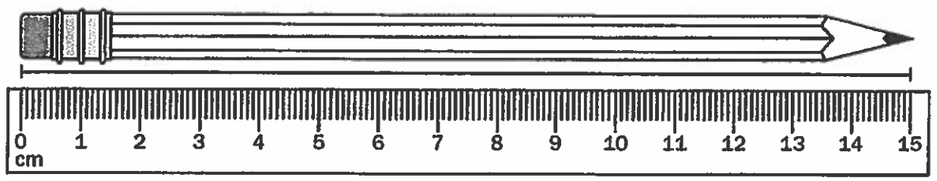

15cm

c.

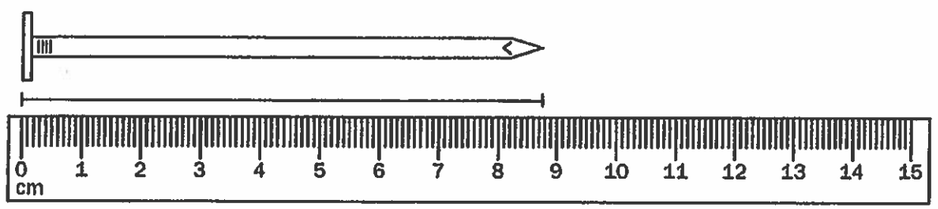

about 9 cm

d.

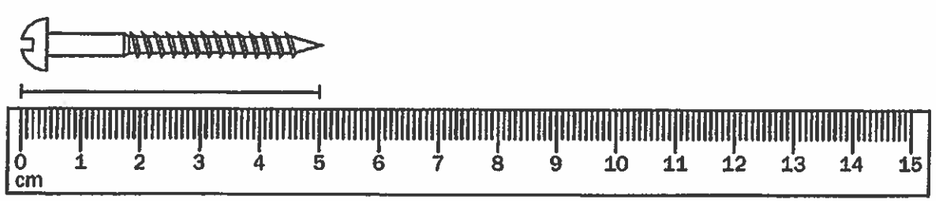

about 5cm